



Prénom : _____

Date : __ / __ / ____

	A	B	C	D	E	F	G
1							
2							
3							
4							
5							
6							
7							

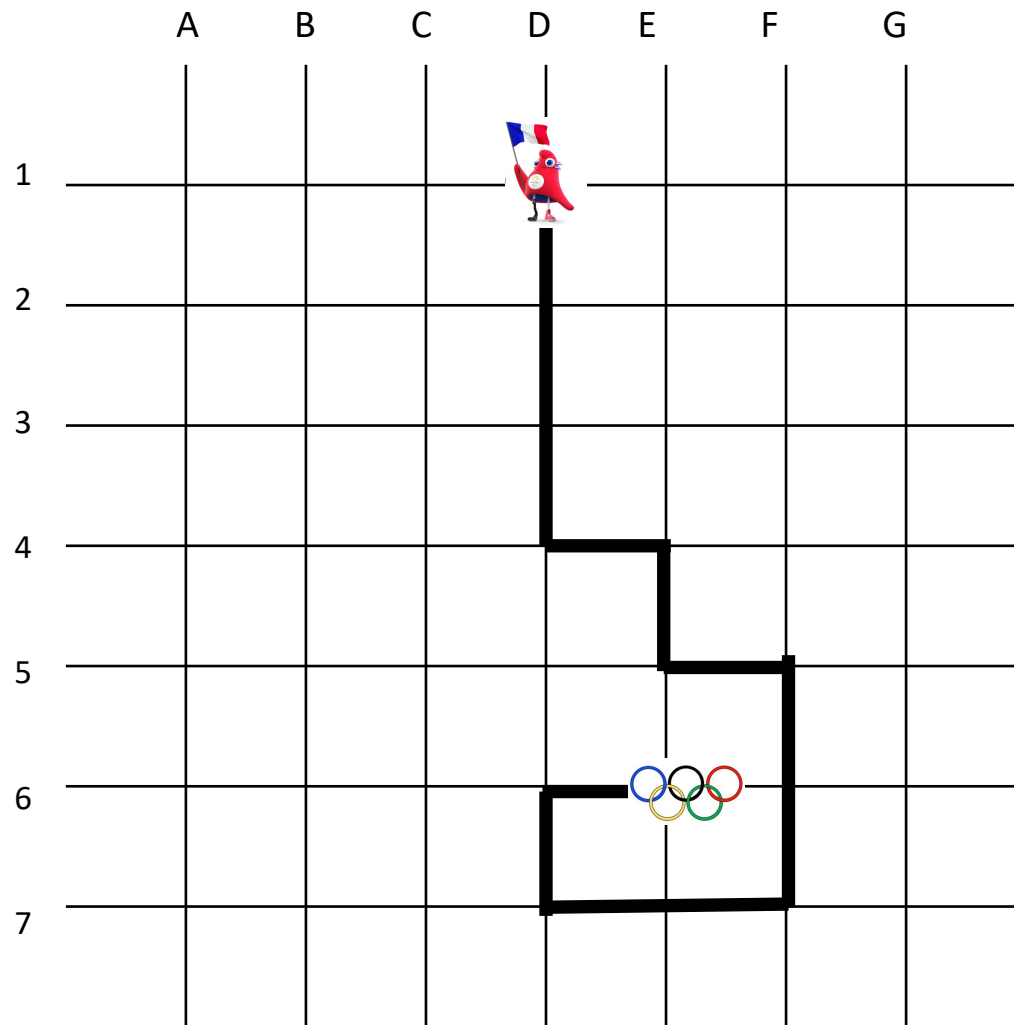
A maze path is drawn on the grid, starting from the mascot at (5, C) and ending at the Olympic rings at (1, G). The path consists of the following segments: (5, C) to (6, C), (6, C) to (6, F), (6, F) to (4, F), (4, F) to (4, D), (4, D) to (2, D), (2, D) to (2, E), (2, E) to (1, E), and (1, E) to (1, G).



(_ _)



(_ _)



(_ _)



(_ _)

